Test Bank for Microeconomics 2nd Edition by Bernheim
Full Download: http://downloadlink.org/product/test-bank-for-microeconomics-2nd-edition-by-bernheim/

Chapter 02

Supply and Demand

Multiple Choice Questions

1. The relationship that shows how much buyers of a product want to buy at each possible price, holding fixed all other factors is called:

   A. a demand curve.
   B. elasticity of demand.
   C. demand function.
   D. an indifference curve.

2. Two products are substitutes if:

   A. an increase in the price of one causes buyers to demand less of the other.
   B. an increase in the price of one causes buyers to demand more of the other.
   C. a decrease in the price of one causes buyers to demand more of the other.
   D. individuals consume the goods together.

3. Two products are complements if:

   A. a decrease in the price of one causes buyers to demand less of the other.
   B. an increase in the price of one causes buyers to demand more of the other.
   C. a decrease in the price of one causes buyers to demand more of the other.
   D. individuals consume the goods together.

Copyright © 2014 McGraw-Hill Education. All rights reserved. No reproduction or distribution without the prior written consent of McGraw-Hill Education.

Full all chapters instant download please go to Solutions Manual, Test Bank site: downloadlink.org

4. If an increase in the price of one good causes buyers to demand less of another good, then the two goods are:

A. normal goods.
B. inferior goods.
C. substitutes.
D. complements.

5. If an increase in the price of one good causes buyers to demand more of another good, then the two goods are:

A. normal goods.
B. inferior goods.
C. substitutes.
D. complements.

Copyright © 2014 McGraw-Hill Education. All rights reserved. No reproduction or distribution without the prior written consent of McGraw-Hill Education.

6.

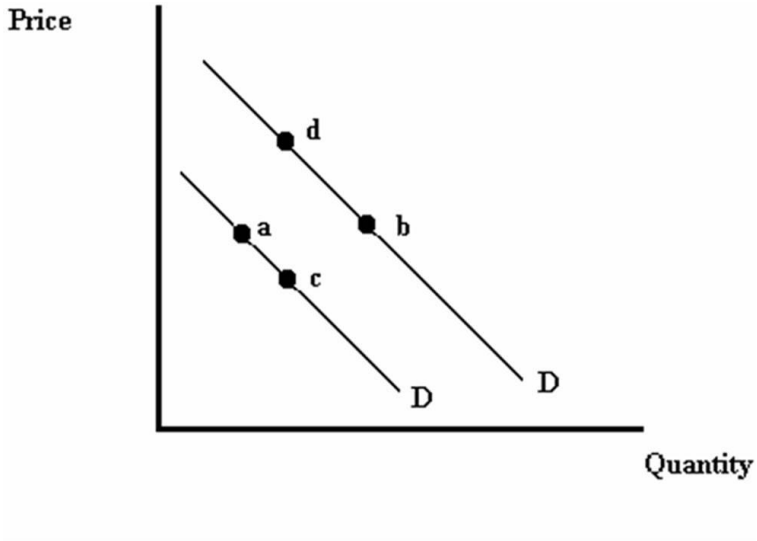

Figure 2.1

Refer to Figure 2.1. A movement from point *a* to point *b* is most likely caused by:

A. a decrease in the price of the good.

B. an increase in consumers' incomes, assuming the good is normal.

C. an increase in the price of a complementary good.

D. a decrease in consumers' incomes, assuming the good is normal.

Copyright © 2014 McGraw-Hill Education. All rights reserved. No reproduction or distribution without the prior written consent of McGraw-Hill Education.

7.

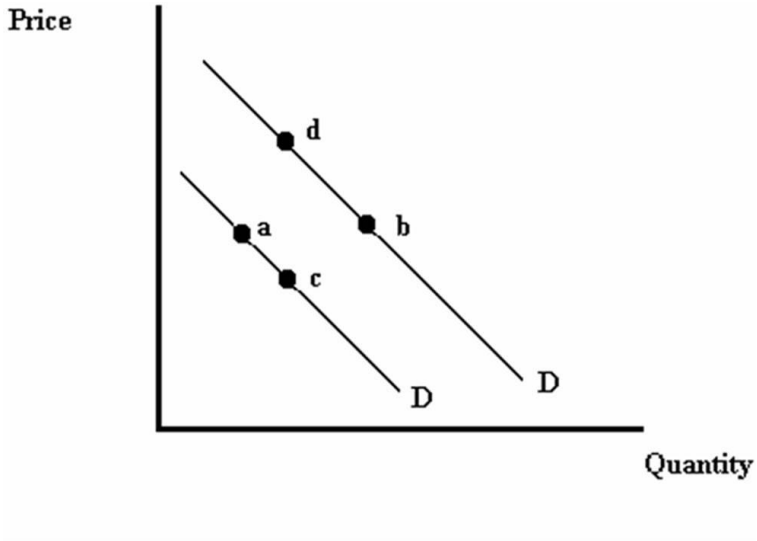

Figure 2.1

Refer to Figure 2.1. A movement from point *a* to point *c* is most likely caused by:

A. a decrease in the price of the good.

B. an increase in consumers' incomes, assuming the good is normal.

C. a decrease in the price of a complementary good.

D. an increase in the price of the good.

8. An increase in the price of a good is shown by a:

A. rightward shift of the demand curve.

B. leftward shift of the demand curve.

C. movement up and to the left along the demand curve.

D. movement down and to the right along the demand curve.

Copyright © 2014 McGraw-Hill Education. All rights reserved. No reproduction or distribution without the prior written consent of McGraw-Hill Education.

9. A change in demand of a good is shown by a:

A. movement along a demand curve.
B. shift of a demand curve.
C. movement along the demand function.
D. shift of the demand function.

10. A product's _____ describes the amount of the product that is demanded for each possible combination of its price and other factors.

A. demand curve
B. price-consumption curve
C. utility function
D. demand function

11. The effect of an increase in the price of gasoline on the demand for sport utility vehicles would be shown by a:

A. rightward shift of the demand curve for sport utility vehicles.
B. leftward shift of the demand curve for sport utility vehicles.
C. movement up and to the left along the demand curve for sport utility vehicles.
D. movement down and to the right along the demand curve for sport utility vehicles.

Copyright © 2014 McGraw-Hill Education. All rights reserved. No reproduction or distribution without the prior written consent of McGraw-Hill Education.

12. Suppose the demand function for cable TV service is given by $Q_{CTV} = 15 - 0.25 \times P_{CTV} + 0.0005 \times M + 0.3 \times P_{STV}$, where Q_{CTV} is the quantity of cable TV demanded (thousands of households), P_{CTV} is the price of cable TV, M is income and P_{STV} is the price of satellite TV service. If consumers' income is $50,000 and the price of satellite TV service is $90, then which of the following gives the demand curve for cable TV?

A. $Q_{CTV} = 17 - 0.25 \times P_{CTV}$
B. $Q_{CTV} = 67 - 0.25 \times P_{CTV}$
C. $Q_{CTV} = 15 - 0.25 \times P_{CTV} + 0.0005 \times M + 0.3 \times P_{STV}$
D. $Q_{CTV} = 13 - 0.25 \times P_{CTV}$

13. Suppose the demand function for cable TV service is given by $Q_{CTV} = 15 - 0.25 \times P_{CTV} + 0.0005 \times M + 0.3 \times P_{STV}$, where Q_{CTV} is the quantity of cable TV demanded (thousands of households), P_{CTV} is the price of cable TV, M is income and P_{STV} is the price of satellite TV service. We can see that:

A. cable TV service is an inferior good.
B. cable TV service is a normal good.
C. cable TV service and satellite TV service are complements.
D. cable TV service and satellite TV service are unrelated to one another.

14. Suppose the demand function for cable TV service is given by $Q_{CTV} = 15 - 0.25 \times P_{CTV} + 0.0005 \times M + 0.3 \times P_{STV}$, Q_{CTV} is the quantity of cable TV demanded (thousands of households), P_{CTV} is the price of cable TV, M is income and P_{STV} is the price of satellite TV service. Suppose consumers' income is $50,000 and the price of satellite TV service is $90. At what price would the demand for cable TV services be equal to 55,000 households?

A. $67
B. $48
C. $12
D. There is not enough information to answer the question.

Copyright © 2014 McGraw-Hill Education. All rights reserved. No reproduction or distribution without the prior written consent of McGraw-Hill Education.

15. Suppose the demand function for cable TV service is given by $Q_{CTV} = 15 - 0.25 \times P_{CTV} + 0.0005 \times M + 0.3 \times P_{STV}$, where Q_{CTV} is the quantity of cable TV demanded (thousands of households), P_{CTV} is the price of cable TV, M is income and P_{STV} is the price of satellite TV service. We can see that:

A. cable TV and satellite TV are substitutes.
B. cable TV and satellite TV are complements.
C. satellite TV is a normal good.
D. satellite TV is an inferior good.

16. Suppose the demand function for cable TV service is given by $Q_{CTV} = 15 - 0.25 \times P_{CTV} + 0.0005 \times M + 0.3 \times P_{STV}$, Q_{CTV} is the quantity of cable TV demanded (thousands of households), P_{CTV} is the price of cable TV, M is income and P_{STV} is the price of satellite TV service. All else equal, a $10 increase in the price of satellite TV will cause the quantity of cable TV demanded to:

A. decrease by 3,000 households.
B. increase by 3,000 households.
C. decrease by 5,000 households.
D. increase by 5,000 households.

17. Suppose the demand function for cable TV service is given by $Q_{CTV} = 15 - 0.25 \times P_{CTV} + 0.0005 \times M + 0.3 \times P_{STV}$, Q_{CTV} is the quantity of cable TV demanded (thousands of households), P_{CTV} is the price of cable TV, M is income and P_{STV} is the price of satellite TV service. Suppose consumers' income is $50,000 and the price of satellite TV service is $90. How many households would demand cable TV if it were free?

A. No households
B. 15,000 households
C. 67,000 households
D. Every household would demand cable TV if it were free.

Copyright © 2014 McGraw-Hill Education. All rights reserved. No reproduction or distribution without the prior written consent of McGraw-Hill Education.

18. A product's _____ shows how much sellers of a product want to sell at each possible price, holding all other factors fixed.

A. supply function
B. supply curve
C. production function
D. total product curve

19. An increase in the price of a good is shown by a:

A. movement up and to the left along the supply curve.
B. movement down and to the right along the supply curve.
C. movement up and to the right along the supply curve.
D. movement down and to the left along the supply curve.

20. An increase in the price of milk would be shown by a:

A. rightward shift of the supply curve for milk.
B. movement up and to the right along the supply curve for milk.
C. leftward shift of the supply curve for milk.
D. movement down and to the left along the supply curve for milk.

21. Oil is an input used to produce gasoline. An increase in the price of oil would be represented by:

A. a leftward shift of the supply curve for gasoline.
B. a rightward shift of the supply curve for gasoline.
C. a movement up and to the right along the supply curve for gasoline.
D. a movement down and to the left along the supply curve for gasoline.

Copyright © 2014 McGraw-Hill Education. All rights reserved. No reproduction or distribution without the prior written consent of McGraw-Hill Education.

22. An improvement in the technology used to produce cell phones would be shown by a:

A. rightward shift of the supply curve for cell phones.
B. leftward shift of the supply curve for cell phones.
C. rightward shift of the demand curve for cell phones.
D. leftward shift of the demand curve for cell phones.

23. A change in the quantity supplied of a good is represented as a:

A. movement along a supply curve.
B. shift of a supply curve.
C. movement along the supply function.
D. shift of the supply function.

24. Which of the following is a factor that affects both the supply of and demand for a good?

A. Technology
B. Price of inputs
C. Consumers' income
D. Government regulations

25. A product's _____ describes the amount of the product that is supplied for each possible combination of its price and other factors.

A. production function
B. supply curve
C. supply function
D. production possibilities curve

Copyright © 2014 McGraw-Hill Education. All rights reserved. No reproduction or distribution without the prior written consent of McGraw-Hill Education.

26.

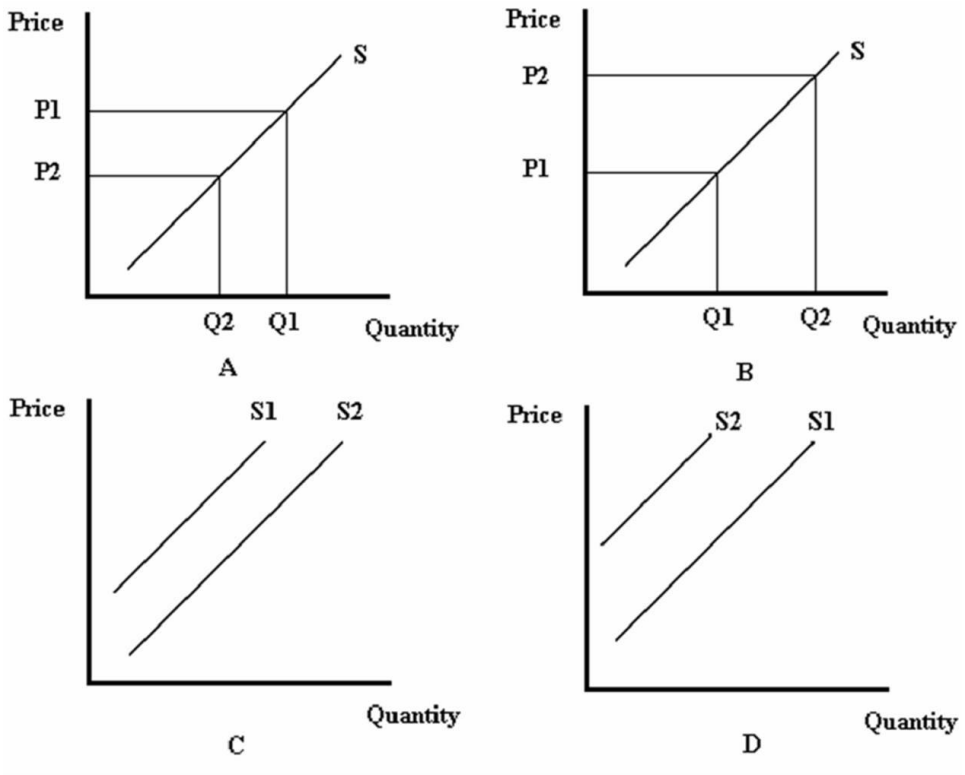

Figure 2.2

Refer to Figure 2.2. Which diagram represents the effect of a lower gasoline price on the supply of gasoline?

A. A

B. B

C. C

D. D

Copyright © 2014 McGraw-Hill Education. All rights reserved. No reproduction or distribution without the prior written consent of McGraw-Hill Education.

27.

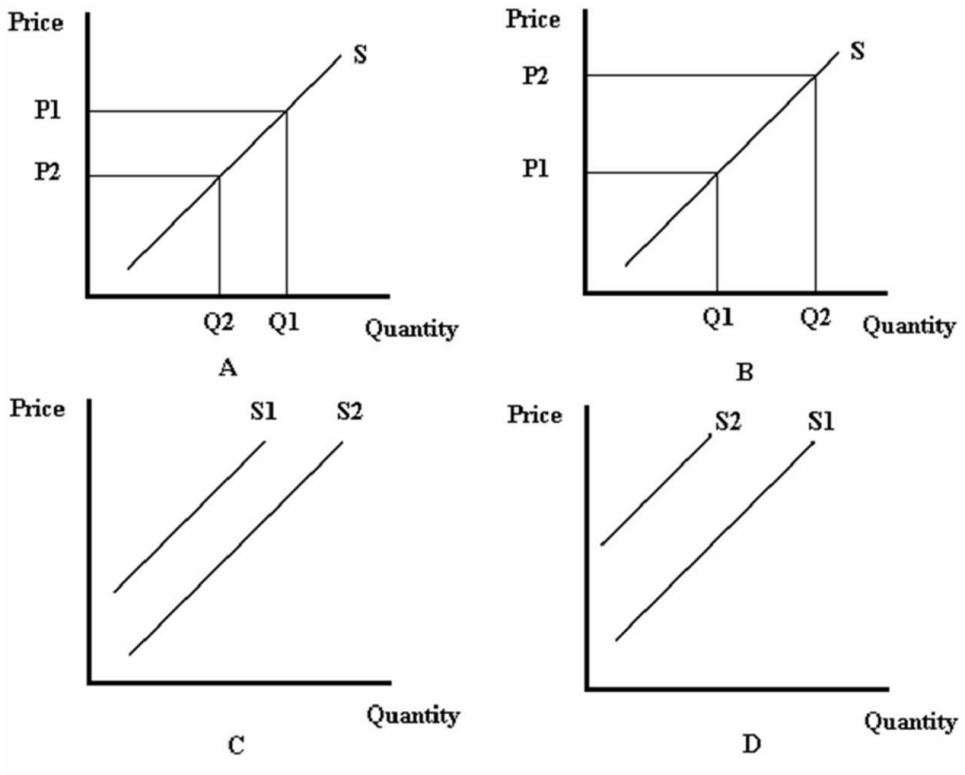

Figure 2.2

Refer to Figure 2.2. Which diagram best represents the effect of lower fertilizer prices on the market for corn?

A. A

B. B

C. C

D. D

Copyright © 2014 McGraw-Hill Education. All rights reserved. No reproduction or distribution without the prior written consent of McGraw-Hill Education.

28. Consider the relationship given by $Q_{Cars} = 100 + 4 \times P_{Cars} - 2 \times P_{Steel} - 0.2 \times P_{Workers}$, where Q_{Cars} is the quantity of cars supplied (in thousands), P_{Cars} is the price of cars (in thousands of dollars), P_{Steel} is the price of steel, and $P_{Workers}$ is the wage earned by autoworkers. If the price of steel is $10 per unit and the price of workers (the wage) is $20, what is the supply curve for cars?

A. $Q_{Cars} = 124 + 4 \times P_{Cars}$
B. $Q_{Cars} = 100 + 4 \times P_{Cars} - 2 \times P_{Steel} - .2 \times P_{Workers}$
C. $Q_{Cars} = 100 + 4 \times P_{Cars}$
D. $Q_{Cars} = 76 + 4 \times P_{Car}$

29. Consider the relationship given by $Q_{Cars} = 100 + 4 \times P_{Cars} - 2 \times P_{Steel} - 0.2 \times P_{Workers}$, where Q_{Cars} is the quantity of cars supplied (in thousands), P_{Cars} is the price of cars (in thousands of dollars), P_{Steel} is the price of steel, and $P_{Workers}$ is the wage earned by autoworkers. What would be the impact of a $15 increase in the price of steel?

A. The quantity of cars supplied would decrease by 30,000 cars.
B. The quantity of cars supplied would increase by 30,000 cars.
C. The quantity of cars supplied would decrease by 7,500 cars.
D. The quantity of cars supplied would increase by 7,500 cars.

30. Consider the relationship given by $Q_{Cars} = 100 + 4 \times P_{Cars} - 2 \times P_{Steel} - 0.2 \times P_{Workers}$, where Q_{Cars} is the quantity of cars supplied (in thousands), P_{Cars} is the price of cars (in thousands of dollars), P_{Steel} is the price of steel, and $P_{Workers}$ is the wage earned by autoworkers. If the price of steel is $10 per unit and the price of workers (the wage) is $20, how many cars will be supplied if the price of cars is $20,000?

A. 96,000
B. 156,000
C. 204,000
D. 960,000

Copyright © 2014 McGraw-Hill Education. All rights reserved. No reproduction or distribution without the prior written consent of McGraw-Hill Education.

31. Consider the relationship given by $Q_{Cars} = 100 + 4 \times P_{Cars} - 2 \times P_{Steel} - 0.2 \times P_{Workers}$, where Q_{Cars} is the quantity of cars supplied (in thousands), P_{Cars} is the price of cars (in thousands of dollars), P_{Steel} is the price of steel, and $P_{Workers}$ is the wage earned by autoworkers. If the price of steel is $10 per unit and the price of workers (the wage) is $20, at what price would there be 164,000 cars supplied?

A. $10,000
B. $16,000
C. $22,000
D. $41,000

32.

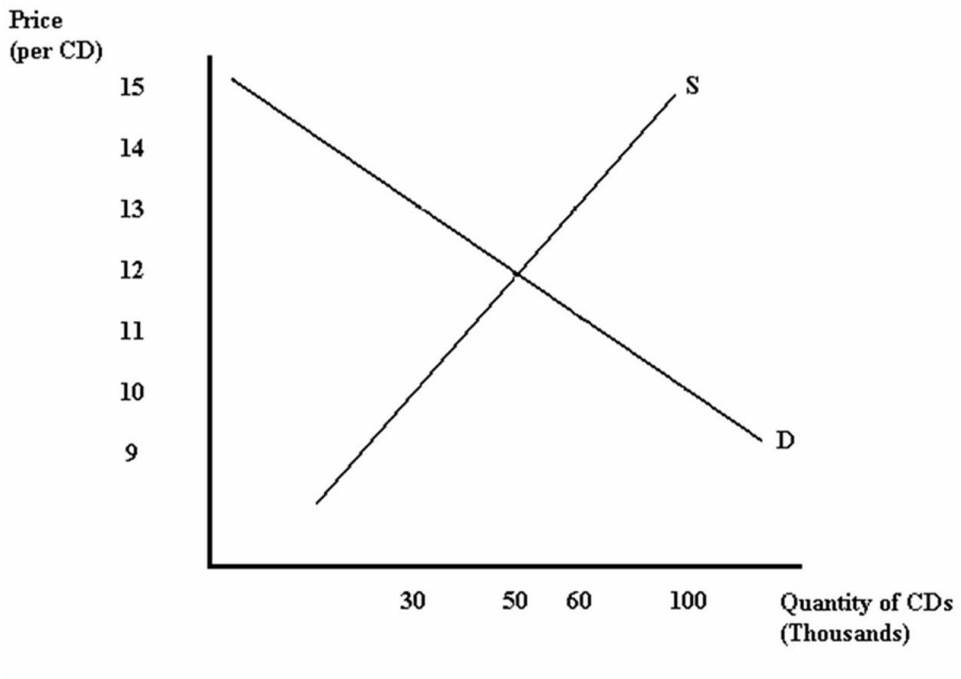

Figure 2.3

Refer to Figure 2.3. At a price of $10 per CD, there would be:

A. excess supply of 70 thousand CDs.
B. excess demand of 50 thousand CDs.
C. excess supply of 50 thousand CDs.
D. excess demand of 70 thousand CDs.

Copyright © 2014 McGraw-Hill Education. All rights reserved. No reproduction or distribution without the prior written consent of McGraw-Hill Education.

33.

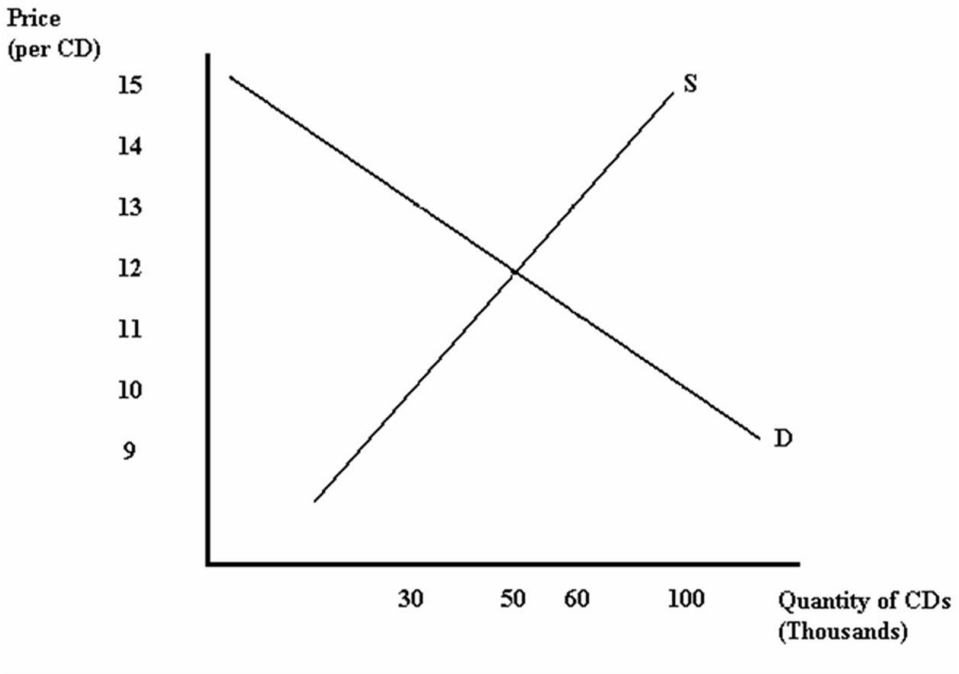

Figure 2.3

Refer to Figure 2.3. At a price of $13 per CD, there would be:

A. excess supply of 30 thousand CDs.

B. excess demand of 10 thousand CDs.

C. excess supply of 60 thousand CDs.

D. excess demand of 60 thousand CDs.

34. Suppose that the demand for movies is given by $Q^d = 30 - 2 \times P_{Movies}$ and the supply is given by $Q^s = 2 + 2 \times P_{Movies}$. What is the equilibrium price and quantity of movies?

A. P_{Movies} = $7, Q = 30

B. P_{Movies} = $2, Q = 30

C. P_{Movies} = $4, Q = 28

D. P_{Movies} = $7, Q = 16

Copyright © 2014 McGraw-Hill Education. All rights reserved. No reproduction or distribution without the prior written consent of McGraw-Hill Education.

35. Which of the following best describes the process that occurs when the price of a good is below equilibrium?

A. The excess demand for the good provides an incentive for buyers to offer a higher price. These higher prices encourage sellers to supply more of the good.
B. The excess supply of the good provides an incentive for buyers to offer a higher price. These higher prices encourage sellers to supply more of the good.
C. The excess demand for the good provides an incentive for buyers to offer a lower price. These lower prices encourage sellers to supply less of the good.
D. The excess supply for the good provides an incentive for buyers to offer a lower price. These lower prices encourage sellers to supply less of the good.

36. Excess supply is:

A. the result of a price that is above equilibrium, causing the quantity demanded to exceed the quantity supplied.
B. the result of a price that is below equilibrium, causing the quantity demanded to exceed the quantity supplied.
C. the result of a price that is above equilibrium, causing the quantity supplied to exceed the quantity demanded.
D. the result of a price that is below equilibrium, causing the quantity supplied to exceed the quantity demanded.

37. Which economist is credited with originating the use of supply and demand analysis?

A. Vernon Smith
B. Adam Smith
C. Alfred Marshall
D. John Maynard Keynes

Copyright © 2014 McGraw-Hill Education. All rights reserved. No reproduction or distribution without the prior written consent of McGraw-Hill Education.

38. Which economist won the Nobel Prize for using experiments to test the model of supply and demand?

A. Vernon Smith
B. Adam Smith
C. Alfred Marshall
D. Steven Levitt

39. Which of the following would result from an increase in the demand for a good?

A. Both equilibrium price and quantity would rise.
B. Both equilibrium price and quantity would fall.
C. Equilibrium price would rise, and equilibrium quantity would fall.
D. Equilibrium quantity would rise, and equilibrium price would fall.

40. Which of the following would result from an increase in the supply of a good?

A. Both equilibrium price and quantity would rise.
B. Both equilibrium price and quantity would fall.
C. Equilibrium price would rise, and equilibrium quantity would fall.
D. Equilibrium quantity would rise, and equilibrium price would fall.

41. Suppose there is a decrease in both the demand for and supply of a good. What happens to equilibrium price and quantity?

A. Equilibrium quantity increases, but the effect on equilibrium price is ambiguous.
B. Equilibrium quantity decreases, but the effect on equilibrium price is ambiguous.
C. Equilibrium price increases, but the effect on equilibrium quantity is ambiguous.
D. Equilibrium price decreases, but the effect on equilibrium quantity is ambiguous.

Copyright © 2014 McGraw-Hill Education. All rights reserved. No reproduction or distribution without the prior written consent of McGraw-Hill Education.

42. According to basic supply and demand analysis, when hurricane Katrina caused oil prices to rise, what happened to the equilibrium price and quantity of sport utility vehicles?

A. Equilibrium price and quantity both increased.
B. Equilibrium price and quantity both decreased.
C. Equilibrium price increased, and equilibrium quantity decreased.
D. Equilibrium price decreased, and equilibrium quantity increased.

43. If the demand for a good increases at the same time the supply of the good decreases, what happens to equilibrium price and quantity?

A. Equilibrium quantity increases, but the effect on equilibrium price is ambiguous.
B. Equilibrium quantity decreases, but the effect on equilibrium price is ambiguous.
C. Equilibrium price increases, but the effect on equilibrium quantity is ambiguous.
D. Equilibrium price decreases, but the effect on equilibrium quantity is ambiguous.

44. What can cause the price of a good to rise?

A. An increase in demand or a decrease in supply
B. An increase in demand or an increase in supply
C. A decrease in demand or an increase in supply
D. A decrease in demand or a decrease in supply

45. What can cause the equilibrium quantity of a good to fall?

A. An increase in demand or an increase in supply
B. A decrease in demand or a decrease in supply
C. An increase in demand or a decrease in supply
D. A decrease in demand or an increase in supply

Copyright © 2014 McGraw-Hill Education. All rights reserved. No reproduction or distribution without the prior written consent of McGraw-Hill Education.

46. Without more information, the supply and demand model cannot predict the effect on price of:

A. a simultaneous decrease in quantity demanded and increase in quantity supplied.
B. a simultaneous decrease in demand and increase in supply.
C. a simultaneous increase in demand and increase in supply.
D. a simultaneous increase in demand and decrease in supply.

47. The _____ the demand curve, the ____ responsive is the amount demanded to price.

A. steeper; less
B. steeper; more
C. flatter; less
D. higher; less

48. Suppose there is an increase in the supply of a good. Which of the following statements is true?

A. The closer the demand curve is to being vertical, the larger the decrease in equilibrium price, and the smaller the increase in equilibrium quantity.
B. The closer the demand curve is to being horizontal, the larger the decrease in equilibrium price, and the smaller the increase in equilibrium quantity.
C. The closer the demand curve is to being vertical, the smaller the decrease in equilibrium price, and the larger the increase in equilibrium quantity.
D. The closer the demand curve is to being vertical, the larger the increase in equilibrium price, and the smaller the decrease in equilibrium quantity.

49. Supply curves tend to be ____ in the _____.

A. steeper; long run
B. flatter; long run
C. flatter; short run
D. negatively-sloped; short run and in the long run

Copyright © 2014 McGraw-Hill Education. All rights reserved. No reproduction or distribution without the prior written consent of McGraw-Hill Education.

50. Which of the following is the formula for the elasticity of Y with respect to X?

A. E = (percent change in Y)/(percent change in X)

B. E = (percent change in X)/(percent change in Y)

C. E = (change in Y)/(change in X)

D. E = (change in X)/(change in Y)

51. Which of the following statements about elasticity measures is true?

A. Elasticities are always positive values.

B. Values that are close to zero indicate greater responsiveness.

C. Values that are further from zero indicate greater responsiveness.

D. Values that are further from zero indicate less elasticity.

52. According to Table 2.1, which presents hypothetical data on price elasticity of demand, which good's demand is most sensitive to changes in price?

Good	Price Elasticity of Demand
Car Repair	-1.2
Bread	-.2
Electricity	-.1
Lamb	-2.7

Table 2.1

A. Car Repair

B. Bread

C. Electricity

D. Lamb

Copyright © 2014 McGraw-Hill Education. All rights reserved. No reproduction or distribution without the prior written consent of McGraw-Hill Education.

53. According to Table 2.1, which presents hypothetical data on price elasticity of demand, which of the following is true about lamb?

Good	Price Elasticity of Demand
Car Repair	-1.2
Bread	-.2
Electricity	-.1
Lamb	-2.7

Table 2.1

A. Each 2.7% change in the price of lamb causes a 1% change in the quantity demanded of lamb.
B. The demand for lamb is inelastic.
C. Each 1% change in the price of lamb causes a 2.7% change in the quantity demanded of lamb.
D. Lamb is a normal good.

54. According to Table 2.1, which presents hypothetical data on price elasticity of demand, which of the following would be true if the price of all four goods were to increase by 3%?

Good	Price Elasticity of Demand
Car Repair	-1.2
Bread	-.2
Electricity	-.1
Lamb	-2.7

Table 2.1

A. The quantity of car repairs demanded would decrease by a smaller percentage than would the quantity of bread demanded.
B. The quantity of car repairs demanded would increase by a smaller percentage than would the quantity of lamb demanded.
C. The quantity of electricity demanded would decrease by a smaller percentage than would the quantity of lamb demanded.
D. The quantity of electricity demanded would increase by a smaller percentage than would the quantity of bread demanded.

Copyright © 2014 McGraw-Hill Education. All rights reserved. No reproduction or distribution without the prior written consent of McGraw-Hill Education.

55. Suppose a good has a demand curve given by Q = 20 - 8 × P. What is the price elasticity of demand if the price is $2?

A. -4
B. -1/16
C. 1/2
D. -1/2

56. For a linear demand curve, demand is ____ elastic at _____ prices.

A. more; higher
B. less; higher
C. more; lower
D. constantly; all

57. Demand is said to be *elastic* when:

A. the percentage change in the amount demanded is smaller than the percentage change in price.
B. the demand curve is relatively flat.
C. the elasticity of demand is less than -1.
D. the elasticity of demand is greater than -1.

58. Demand is said to be *perfectly inelastic* when:

A. the demand curve is horizontal.
B. the elasticity of demand is infinite.
C. the elasticity of demand is zero.
D. consumers are highly responsive to change in the price of a good.

Copyright © 2014 McGraw-Hill Education. All rights reserved. No reproduction or distribution without the prior written consent of McGraw-Hill Education.

59.

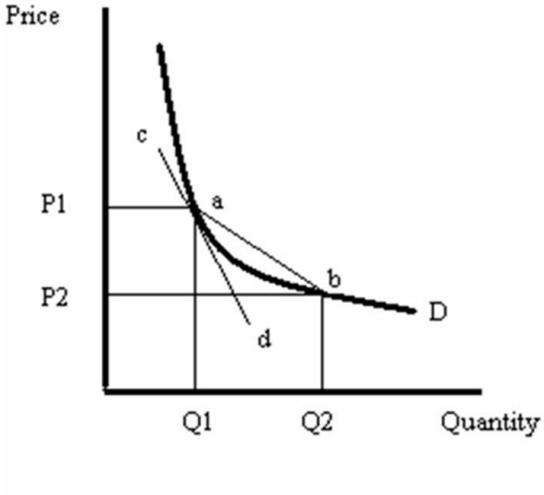

Figure 2.4

Refer to Figure 2.4. The elasticity of demand at point *a* is given by:

A. the slope of line *cd* times (P1/Q1).

B. the slope of line *ab* times (Q1/P1).

C. the inverse of the slope of line *cd* times (P1/Q1).

D. the inverse of the slope of line *ab* times (Q1/P1).

60. Isoelastic demand means that:

A. the elasticity of demand is equal to -1.

B. demand is completely unresponsive to price.

C. the elasticity is demand is infinite.

D. the demand function has the same elasticity at every price.

61. If a firm knows that the demand for its product is inelastic, it could generate more revenue by:

A. lowering the price, because the resulting change in sales would be relatively large.

B. raising the price, because the resulting change in sales would be relatively large.

C. lowering the price, because the resulting change in sales would be relatively small.

D. raising the price, because the resulting change in sales would be relatively small.

Copyright © 2014 McGraw-Hill Education. All rights reserved. No reproduction or distribution without the prior written consent of McGraw-Hill Education.

62. Total expenditures on a company's product will be largest when it is priced such that the elasticity of demand:

A. equals -1.
B. is greater than -1.
C. is less than -1.
D. equals 0.

63. In general, supply curves with an elasticity of supply between 0 and 1 are referred to as:

A. inelastic.
B. elastic.
C. perfectly elastic.
D. perfectly inelastic.

64. When the demand curve shifts, the ____ elastic the supply curve at the initial equilibrium price, the _____ the change in equilibrium price and the _____ the change in equilibrium quantity.

A. more; larger; smaller
B. less; larger; smaller
C. more; larger; larger
D. less; smaller; larger

65. An inferior good is characterized by:

A. a positive income elasticity of demand.
B. a negative income elasticity of demand.
C. a negative price elasticity of demand.
D. a positive price elasticity of demand.

Copyright © 2014 McGraw-Hill Education. All rights reserved. No reproduction or distribution without the prior written consent of McGraw-Hill Education.

66. Complements are characterized by:

A. negative cross-price elasticity of demand.

B. positive cross-price elasticity of demand.

C. cross-price elasticity of demand equal to zero.

D. cross price elasticity of demand equal to -1.

67. Refer to Table 2.2, which presents hypothetical data on cross-price elasticity of demand estimates. Which goods are the *best* substitutes?

Demand Change	Price Change	Cross-Price Elasticity
Coke	Pepsi	0.70
Hard Liquor	Beer	-0.11
Beef	Chicken	0.02
Cheese	Butter	-0.61

Table 2.2

A. Coke and Pepsi

B. Hard Liquor and Beer

C. Beef and Chicken

D. Cheese and Butter

68. Suppose that when the price of hot dogs is $2 per package, there is a demand for 10,000 bags of hot dog buns. When the price of hot dogs is $3 per package, the demand for hot dog buns falls to 8,000 bags. What is the cross-price elasticity of demand for hot dogs and hot dog buns?

A. -0.4

B. -0.25

C. 4

D. 0.25

Copyright © 2014 McGraw-Hill Education. All rights reserved. No reproduction or distribution without the prior written consent of McGraw-Hill Education.

69. According to the text, which of the following statements is true?

A. The price elasticity of Honda Accords exceeds the price elasticity of demand for BMWs.
B. The price elasticity of BMWs exceeds the price elasticity of demand for Honda Accords.
C. The cross-price elasticity of demand for Hondas and BMWs is relatively large.
D. The income elasticity of demand for BMWs is negative.

70. Along a straight-line demand curve:

A. both the slope and the price elasticity are constant.
B. the slope is constant but the price elasticity is not.
C. the slope is not constant, but the price elasticity is.
D. neither the slope nor the price elasticity is constant.

Essay Questions

Copyright © 2014 McGraw-Hill Education. All rights reserved. No reproduction or distribution without the prior written consent of McGraw-Hill Education.

71. What is the difference between a change in demand and a change in the quantity demanded of a good? Illustrate you answer using carefully labeled graphs.

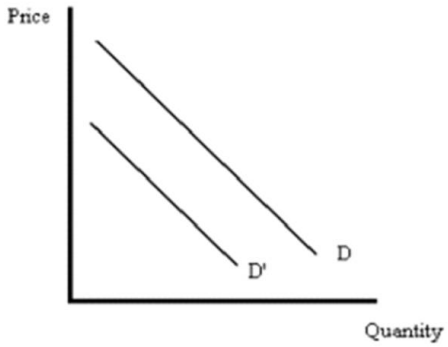

A change (decrease) in demand.

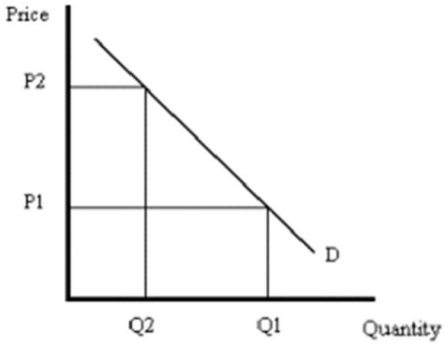

A change (decrease) in quantity demanded.

Copyright © 2014 McGraw-Hill Education. All rights reserved. No reproduction or distribution without the prior written consent of McGraw-Hill Education.

72.

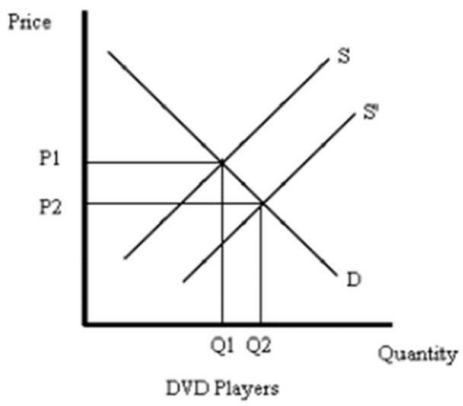

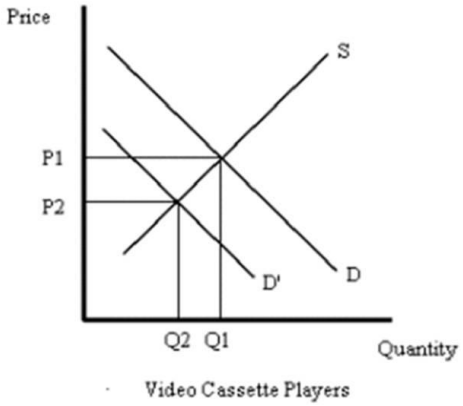

Using a graph, explain how an increase in technology will affect the equilibrium price and quantity of DVD players. Again using a graph, explain what happens in the market for video cassette recorders.

73. Suppose bad weather destroys a significant portion of the nations' corn crop. Will total expenditures on corn increase or decrease? Illustrate your answer with a graph.

Copyright © 2014 McGraw-Hill Education. All rights reserved. No reproduction or distribution without the prior written consent of McGraw-Hill Education.

74. Recall that a linear demand curve has the form Q = A - BP, where P is price and A and B are positive numbers. Suppose that when price is $5 the amount demanded is 100 and the elasticity of demand is -2. What are the values of A and B?

75. Why are total expenditures on a good maximized at the point on the demand curve where the price elasticity of demand equals -1? Explain your answer using the appropriate algebra.

76. Suppose that an increase in oil prices causes the supply curve of gasoline to shift. Using a graph, illustrate the resulting changes in equilibrium price and quantity in both the short run and the long run.

Copyright © 2014 McGraw-Hill Education. All rights reserved. No reproduction or distribution without the prior written consent of McGraw-Hill Education.

77. Suppose the demand function for the Toyota Camry is given by $Q_d = 500 - 12P_C + 10P_H - 5P_G + 0.0001M$, where P_C is the price of the Toyota Camry (in thousands), P_H is the price of the Honda Accord (in thousands), P_G is the price of gas (per gallon) and M is income. Further, suppose the supply curve for the Toyota Camry is given by $Qs = 20P_C - 55$.

a. What is the demand curve for the Toyota Camry if the price of the Accord is $25,000, gas is $2 per gallon and income is $50,000?

b. What is the equilibrium price and quantity in the market for Toyota Camrys?

c. Is demand elastic or inelastic at the equilibrium price?

d. What is the cross price elasticity of demand between Camrys and Accords at equilibrium?

e. What is the income elasticity of demand for Camrys at equilibrium?

Copyright © 2014 McGraw-Hill Education. All rights reserved. No reproduction or distribution without the prior written consent of McGraw-Hill Education.

Chapter 02 Supply and Demand Answer Key

Multiple Choice Questions

1. The relationship that shows how much buyers of a product want to buy at each possible price, holding fixed all other factors is called:

   A. a demand curve.
   B. elasticity of demand.
   C. demand function.
   D. an indifference curve.

AACSB: Reflective Thinking
Blooms: Remember
Difficulty: 1 Easy
Topic: Demand

2. Two products are substitutes if:

   A. an increase in the price of one causes buyers to demand less of the other.
   B. an increase in the price of one causes buyers to demand more of the other.
   C. a decrease in the price of one causes buyers to demand more of the other.
   D. individuals consume the goods together.

AACSB: Reflective Thinking
Blooms: Remember
Difficulty: 1 Easy
Topic: Demand

Copyright © 2014 McGraw-Hill Education. All rights reserved. No reproduction or distribution without the prior written consent of McGraw-Hill Education.

3. Two products are complements if:

A. a decrease in the price of one causes buyers to demand less of the other.
B. an increase in the price of one causes buyers to demand more of the other.
C. a decrease in the price of one causes buyers to demand more of the other.
D. individuals consume the goods together.

AACSB: Reflective Thinking
Blooms: Remember
Difficulty: 1 Easy
Topic: Demand

4. If an increase in the price of one good causes buyers to demand less of another good, then the two goods are:

A. normal goods.
B. inferior goods.
C. substitutes.
D. complements.

AACSB: Reflective Thinking
Blooms: Remember
Difficulty: 1 Easy
Topic: Demand

5. If an increase in the price of one good causes buyers to demand more of another good, then the two goods are:

A. normal goods.
B. inferior goods.
C. substitutes.
D. complements.

AACSB: Reflective Thinking
Blooms: Remember
Difficulty: 1 Easy
Topic: Demand

Copyright © 2014 McGraw-Hill Education. All rights reserved. No reproduction or distribution without the prior written consent of McGraw-Hill Education.

6.

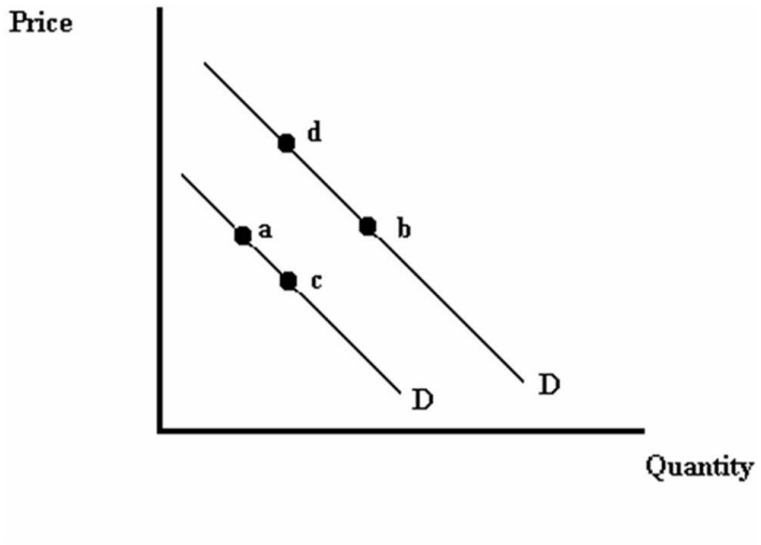

Figure 2.1

Refer to Figure 2.1. A movement from point *a* to point *b* is most likely caused by:

A. a decrease in the price of the good.

B. an increase in consumers' incomes, assuming the good is normal.

C. an increase in the price of a complementary good.

D. a decrease in consumers' incomes, assuming the good is normal.

AACSB: Analytic
Blooms: Understand
Difficulty: 2 Medium
Topic: Demand

Copyright © 2014 McGraw-Hill Education. All rights reserved. No reproduction or distribution without the prior written consent of McGraw-Hill Education.

7.

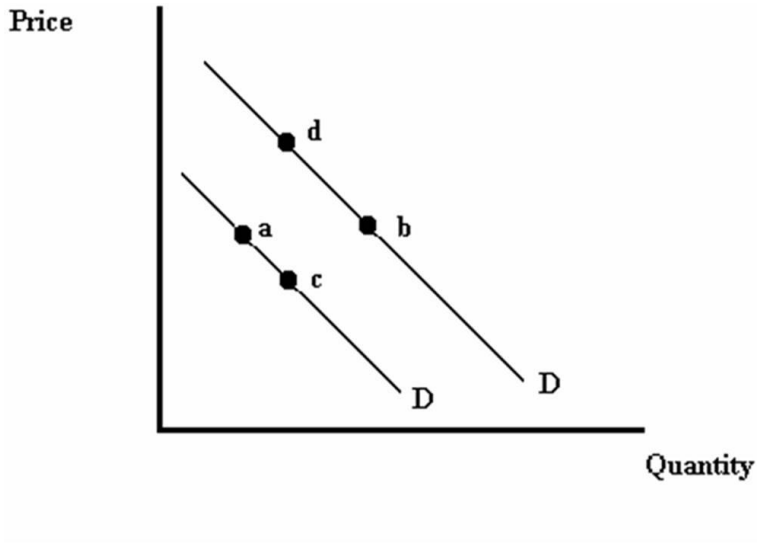

Figure 2.1

Refer to Figure 2.1. A movement from point *a* to point *c* is most likely caused by:

A. a decrease in the price of the good.
B. an increase in consumers' incomes, assuming the good is normal.
C. a decrease in the price of a complementary good.
D. an increase in the price of the good.

AACSB: Analytic
Blooms: Understand
Difficulty: 2 Medium
Topic: Demand

8. An increase in the price of a good is shown by a:

A. rightward shift of the demand curve.
B. leftward shift of the demand curve.
C. movement up and to the left along the demand curve.
D. movement down and to the right along the demand curve.

AACSB: Reflective Thinking
Blooms: Remember
Difficulty: 1 Easy
Topic: Demand

Copyright © 2014 McGraw-Hill Education. All rights reserved. No reproduction or distribution without the prior written consent of McGraw-Hill Education.

9. A change in demand of a good is shown by a:

A. movement along a demand curve.
B. shift of a demand curve.
C. movement along the demand function.
D. shift of the demand function.

AACSB: Reflective Thinking
Blooms: Remember
Difficulty: 1 Easy
Topic: Demand

10. A product's _____ describes the amount of the product that is demanded for each possible combination of its price and other factors.

A. demand curve
B. price-consumption curve
C. utility function
D. demand function

AACSB: Reflective Thinking
Blooms: Remember
Difficulty: 1 Easy
Topic: Demand

11. The effect of an increase in the price of gasoline on the demand for sport utility vehicles would be shown by a:

A. rightward shift of the demand curve for sport utility vehicles.
B. leftward shift of the demand curve for sport utility vehicles.
C. movement up and to the left along the demand curve for sport utility vehicles.
D. movement down and to the right along the demand curve for sport utility vehicles.

AACSB: Analytic
Blooms: Understand
Difficulty: 2 Medium

Copyright © 2014 McGraw-Hill Education. All rights reserved. No reproduction or distribution without the prior written consent of McGraw-Hill Education.

Topic: Demand

12. Suppose the demand function for cable TV service is given by $Q_{CTV} = 15 - 0.25 \times P_{CTV} + 0.0005 \times M + 0.3 \times P_{STV}$, where Q_{CTV} is the quantity of cable TV demanded (thousands of households), P_{CTV} is the price of cable TV, M is income and P_{STV} is the price of satellite TV service. If consumers' income is $50,000 and the price of satellite TV service is $90, then which of the following gives the demand curve for cable TV?

A. $Q_{CTV} = 17 - 0.25 \times P_{CTV}$
B. $Q_{CTV} = 67 - 0.25 \times P_{CTV}$
C. $Q_{CTV} = 15 - 0.25 \times P_{CTV} + 0.0005 \times M + 0.3 \times P_{STV}$
D. $Q_{CTV} = 13 - 0.25 \times P_{CTV}$

AACSB: Analytic
Blooms: Apply
Difficulty: 3 Hard
Topic: Demand

13. Suppose the demand function for cable TV service is given by $Q_{CTV} = 15 - 0.25 \times P_{CTV} + 0.0005 \times M + 0.3 \times P_{STV}$, where Q_{CTV} is the quantity of cable TV demanded (thousands of households), P_{CTV} is the price of cable TV, M is income and P_{STV} is the price of satellite TV service. We can see that:

A. cable TV service is an inferior good.
B. cable TV service is a normal good.
C. cable TV service and satellite TV service are complements.
D. cable TV service and satellite TV service are unrelated to one another.

AACSB: Analytic
Blooms: Apply
Difficulty: 3 Hard
Topic: Demand

Copyright © 2014 McGraw-Hill Education. All rights reserved. No reproduction or distribution without the prior written consent of McGraw-Hill Education.

14. Suppose the demand function for cable TV service is given by $Q_{CTV} = 15 - 0.25 \times P_{CTV} + 0.0005 \times M + 0.3 \times P_{STV}$, Q_{CTV} is the quantity of cable TV demanded (thousands of households), P_{CTV} is the price of cable TV, M is income and P_{STV} is the price of satellite TV service. Suppose consumers' income is $50,000 and the price of satellite TV service is $90. At what price would the demand for cable TV services be equal to 55,000 households?

A. $67
B. $48
C. $12
D. There is not enough information to answer the question.

AACSB: Analytic
Blooms: Apply
Difficulty: 3 Hard
Topic: Demand

15. Suppose the demand function for cable TV service is given by $Q_{CTV} = 15 - 0.25 \times P_{CTV} + 0.0005 \times M + 0.3 \times P_{STV}$, where Q_{CTV} is the quantity of cable TV demanded (thousands of households), P_{CTV} is the price of cable TV, M is income and P_{STV} is the price of satellite TV service. We can see that:

A. cable TV and satellite TV are substitutes.
B. cable TV and satellite TV are complements.
C. satellite TV is a normal good.
D. satellite TV is an inferior good.

AACSB: Analytic
Blooms: Apply
Difficulty: 3 Hard
Topic: Demand

Copyright © 2014 McGraw-Hill Education. All rights reserved. No reproduction or distribution without the prior written consent of McGraw-Hill Education.

16. Suppose the demand function for cable TV service is given by $Q_{CTV} = 15 - 0.25 \times P_{CTV} + 0.0005 \times M + 0.3 \times P_{STV}$, Q_{CTV} is the quantity of cable TV demanded (thousands of households), P_{CTV} is the price of cable TV, M is income and P_{STV} is the price of satellite TV service. All else equal, a $10 increase in the price of satellite TV will cause the quantity of cable TV demanded to:

A. decrease by 3,000 households.
B. increase by 3,000 households.
C. decrease by 5,000 households.
D. increase by 5,000 households.

AACSB: Analytic
Blooms: Apply
Difficulty: 3 Hard
Topic: Demand

17. Suppose the demand function for cable TV service is given by $Q_{CTV} = 15 - 0.25 \times P_{CTV} + 0.0005 \times M + 0.3 \times P_{STV}$, Q_{CTV} is the quantity of cable TV demanded (thousands of households), P_{CTV} is the price of cable TV, M is income and P_{STV} is the price of satellite TV service. Suppose consumers' income is $50,000 and the price of satellite TV service is $90. How many households would demand cable TV if it were free?

A. No households
B. 15,000 households
C. 67,000 households
D. Every household would demand cable TV if it were free.

AACSB: Analytic
Blooms: Apply
Difficulty: 3 Hard
Topic: Demand

Copyright © 2014 McGraw-Hill Education. All rights reserved. No reproduction or distribution without the prior written consent of McGraw-Hill Education.

18. A product's _____ shows how much sellers of a product want to sell at each possible price, holding all other factors fixed.

A. supply function
B. supply curve
C. production function
D. total product curve

AACSB: Reflective Thinking
Blooms: Remember
Difficulty: 1 Easy
Topic: Supply

19. An increase in the price of a good is shown by a:

A. movement up and to the left along the supply curve.
B. movement down and to the right along the supply curve.
C. movement up and to the right along the supply curve.
D. movement down and to the left along the supply curve.

AACSB: Reflective Thinking
Blooms: Remember
Difficulty: 1 Easy
Topic: Supply

20. An increase in the price of milk would be shown by a:

A. rightward shift of the supply curve for milk.
B. movement up and to the right along the supply curve for milk.
C. leftward shift of the supply curve for milk.
D. movement down and to the left along the supply curve for milk.

AACSB: Analytic
Blooms: Understand
Difficulty: 2 Medium
Topic: Supply

Copyright © 2014 McGraw-Hill Education. All rights reserved. No reproduction or distribution without the prior written consent of McGraw-Hill Education.

21. Oil is an input used to produce gasoline. An increase in the price of oil would be represented by:

A. a leftward shift of the supply curve for gasoline.
B. a rightward shift of the supply curve for gasoline.
C. a movement up and to the right along the supply curve for gasoline.
D. a movement down and to the left along the supply curve for gasoline.

AACSB: Analytic
Blooms: Understand
Difficulty: 2 Medium
Topic: Supply

22. An improvement in the technology used to produce cell phones would be shown by a:

A. rightward shift of the supply curve for cell phones.
B. leftward shift of the supply curve for cell phones.
C. rightward shift of the demand curve for cell phones.
D. leftward shift of the demand curve for cell phones.

AACSB: Analytic
Blooms: Understand
Difficulty: 2 Medium
Topic: Supply

23. A change in the quantity supplied of a good is represented as a:

A. movement along a supply curve.
B. shift of a supply curve.
C. movement along the supply function.
D. shift of the supply function.

AACSB: Reflective Thinking
Blooms: Remember
Difficulty: 1 Easy
Topic: Supply

Copyright © 2014 McGraw-Hill Education. All rights reserved. No reproduction or distribution without the prior written consent of McGraw-Hill Education.

24. Which of the following is a factor that affects both the supply of and demand for a good?

A. Technology
B. Price of inputs
C. Consumers' income
D. Government regulations

AACSB: Reflective Thinking
Blooms: Remember
Difficulty: 1 Easy
Topic: Supply

25. A product's _____ describes the amount of the product that is supplied for each possible combination of its price and other factors.

A. production function
B. supply curve
C. supply function
D. production possibilities curve

AACSB: Reflective Thinking
Blooms: Remember
Difficulty: 1 Easy
Topic: Supply

Copyright © 2014 McGraw-Hill Education. All rights reserved. No reproduction or distribution without the prior written consent of McGraw-Hill Education.

26.

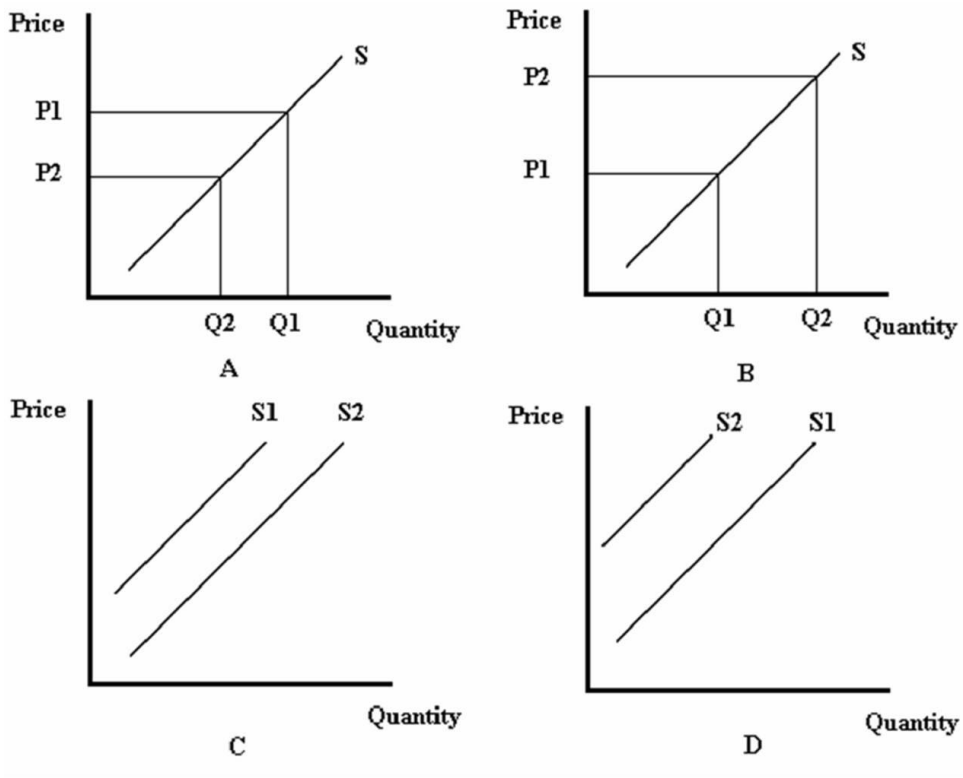

Figure 2.2

Refer to Figure 2.2. Which diagram represents the effect of a lower gasoline price on the supply of gasoline?

A. A
B. B
C. C
D. D

AACSB: Analytic
Blooms: Apply
Difficulty: 3 Hard
Topic: Supply

Copyright © 2014 McGraw-Hill Education. All rights reserved. No reproduction or distribution without the prior written consent of McGraw-Hill Education.

27.

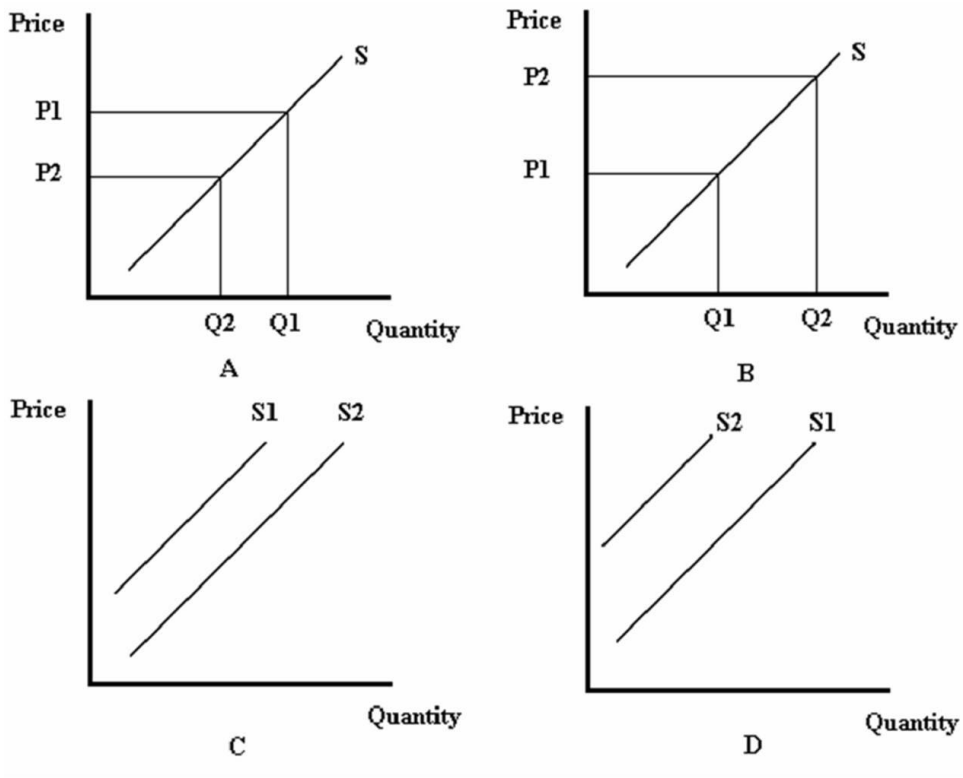

Figure 2.2

Refer to Figure 2.2. Which diagram best represents the effect of lower fertilizer prices on the market for corn?

A. A
B. B
C. C
D. D

AACSB: Analytic
Blooms: Apply
Difficulty: 3 Hard
Topic: Supply

Copyright © 2014 McGraw-Hill Education. All rights reserved. No reproduction or distribution without the prior written consent of McGraw-Hill Education.

28. Consider the relationship given by $Q_{Cars} = 100 + 4 \times P_{Cars} - 2 \times P_{Steel} - 0.2 \times P_{Workers}$, where Q_{Cars} is the quantity of cars supplied (in thousands), P_{Cars} is the price of cars (in thousands of dollars), P_{Steel} is the price of steel, and $P_{Workers}$ is the wage earned by autoworkers. If the price of steel is $10 per unit and the price of workers (the wage) is $20, what is the supply curve for cars?

A. $Q_{Cars} = 124 + 4 \times P_{Cars}$
B. $Q_{Cars} = 100 + 4 \times P_{Cars} - 2 \times P_{Steel} - .2 \times P_{Workers}$
C. $Q_{Cars} = 100 + 4 \times P_{Cars}$
D. $Q_{Cars} = 76 + 4 \times P_{Car}$

AACSB: Analytic
Blooms: Apply
Difficulty: 3 Hard
Topic: Supply

29. Consider the relationship given by $Q_{Cars} = 100 + 4 \times P_{Cars} - 2 \times P_{Steel} - 0.2 \times P_{Workers}$, where Q_{Cars} is the quantity of cars supplied (in thousands), P_{Cars} is the price of cars (in thousands of dollars), P_{Steel} is the price of steel, and $P_{Workers}$ is the wage earned by autoworkers. What would be the impact of a $15 increase in the price of steel?

A. The quantity of cars supplied would decrease by 30,000 cars.
B. The quantity of cars supplied would increase by 30,000 cars.
C. The quantity of cars supplied would decrease by 7,500 cars.
D. The quantity of cars supplied would increase by 7,500 cars.

AACSB: Analytic
Blooms: Apply
Difficulty: 3 Hard
Topic: Supply

Copyright © 2014 McGraw-Hill Education. All rights reserved. No reproduction or distribution without the prior written consent of McGraw-Hill Education.

30. Consider the relationship given by $Q_{Cars} = 100 + 4 \times P_{Cars} - 2 \times P_{Steel} - 0.2 \times P_{Workers}$, where Q_{Cars} is the quantity of cars supplied (in thousands), P_{Cars} is the price of cars (in thousands of dollars), P_{Steel} is the price of steel, and $P_{Workers}$ is the wage earned by autoworkers. If the price of steel is $10 per unit and the price of workers (the wage) is $20, how many cars will be supplied if the price of cars is $20,000?

A. 96,000
B. 156,000
C. 204,000
D. 960,000

AACSB: Analytic
Blooms: Apply
Difficulty: 3 Hard
Topic: Supply

31. Consider the relationship given by $Q_{Cars} = 100 + 4 \times P_{Cars} - 2 \times P_{Steel} - 0.2 \times P_{Workers}$, where Q_{Cars} is the quantity of cars supplied (in thousands), P_{Cars} is the price of cars (in thousands of dollars), P_{Steel} is the price of steel, and $P_{Workers}$ is the wage earned by autoworkers. If the price of steel is $10 per unit and the price of workers (the wage) is $20, at what price would there be 164,000 cars supplied?

A. $10,000
B. $16,000
C. $22,000
D. $41,000

AACSB: Analytic
Blooms: Apply
Difficulty: 3 Hard
Topic: Supply

Copyright © 2014 McGraw-Hill Education. All rights reserved. No reproduction or distribution without the prior written consent of McGraw-Hill Education.

32.

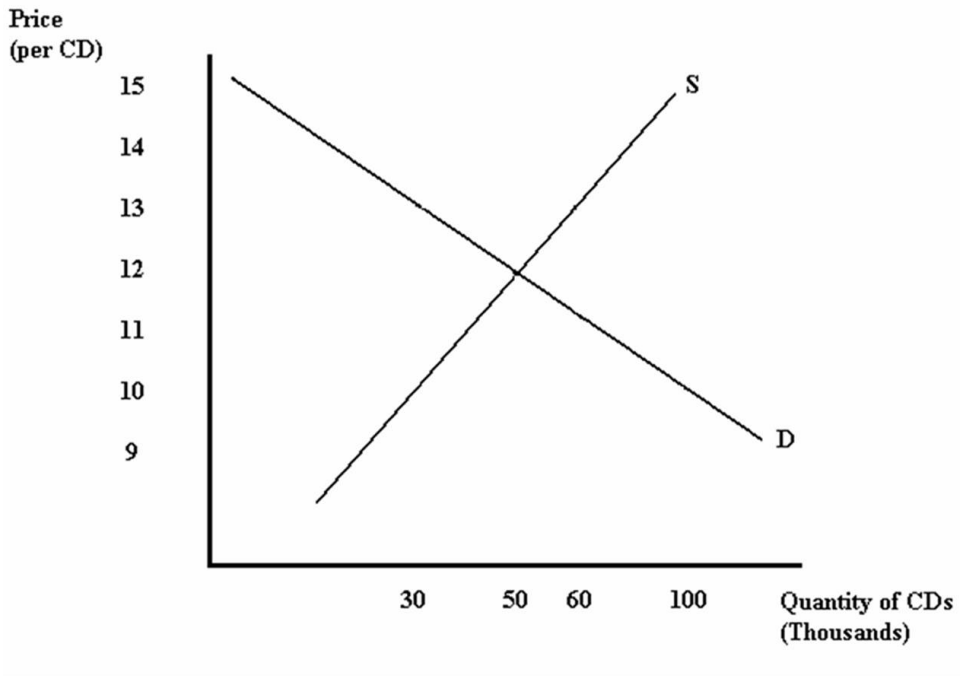

Figure 2.3

Refer to Figure 2.3. At a price of $10 per CD, there would be:

A. excess supply of 70 thousand CDs.
B. excess demand of 50 thousand CDs.
C. excess supply of 50 thousand CDs.
D. excess demand of 70 thousand CDs.

AACSB: Analytic
Blooms: Apply
Difficulty: 3 Hard
Topic: Market Equilibrium

Copyright © 2014 McGraw-Hill Education. All rights reserved. No reproduction or distribution without the prior written consent of McGraw-Hill Education.

33.

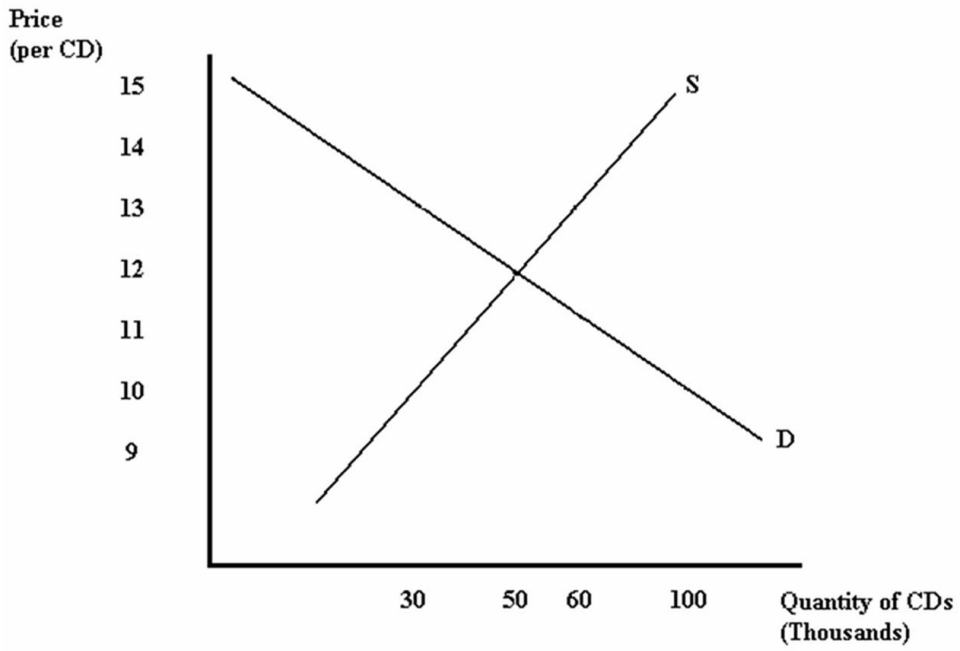

Figure 2.3

Refer to Figure 2.3. At a price of $13 per CD, there would be:

A. excess supply of 30 thousand CDs.
B. excess demand of 10 thousand CDs.
C. excess supply of 60 thousand CDs.
D. excess demand of 60 thousand CDs.

AACSB: Analytic
Blooms: Apply
Difficulty: 3 Hard
Topic: Market Equilibrium

Copyright © 2014 McGraw-Hill Education. All rights reserved. No reproduction or distribution without the prior written consent of McGraw-Hill Education.

34. Suppose that the demand for movies is given by $Q^d = 30 - 2 \times P_{Movies}$ and the supply is given by $Q^s = 2 + 2 \times P_{Movies}$. What is the equilibrium price and quantity of movies?

A. $P_{Movies} = \$7$, $Q = 30$
B. $P_{Movies} = \$2$, $Q = 30$
C. $P_{Movies} = \$4$, $Q = 28$
D. $P_{Movies} = \$7$, $Q = 16$

AACSB: Analytic
Blooms: Apply
Difficulty: 3 Hard
Topic: Market Equilibrium

35. Which of the following best describes the process that occurs when the price of a good is below equilibrium?

A. The excess demand for the good provides an incentive for buyers to offer a higher price. These higher prices encourage sellers to supply more of the good.
B. The excess supply of the good provides an incentive for buyers to offer a higher price. These higher prices encourage sellers to supply more of the good.
C. The excess demand for the good provides an incentive for buyers to offer a lower price. These lower prices encourage sellers to supply less of the good.
D. The excess supply for the good provides an incentive for buyers to offer a lower price. These lower prices encourage sellers to supply less of the good.

AACSB: Reflective Thinking
Blooms: Remember
Difficulty: 1 Easy
Topic: Market Equilibrium

Copyright © 2014 McGraw-Hill Education. All rights reserved. No reproduction or distribution without the prior written consent of McGraw-Hill Education.

36. Excess supply is:

A. the result of a price that is above equilibrium, causing the quantity demanded to exceed the quantity supplied.
B. the result of a price that is below equilibrium, causing the quantity demanded to exceed the quantity supplied.
C. the result of a price that is above equilibrium, causing the quantity supplied to exceed the quantity demanded.
D. the result of a price that is below equilibrium, causing the quantity supplied to exceed the quantity demanded.

AACSB: Reflective Thinking
Blooms: Remember
Difficulty: 1 Easy
Topic: Market Equilibrium

37. Which economist is credited with originating the use of supply and demand analysis?

A. Vernon Smith
B. Adam Smith
C. Alfred Marshall
D. John Maynard Keynes

AACSB: Reflective Thinking
Blooms: Remember
Difficulty: 1 Easy
Topic: Market Equilibrium

Copyright © 2014 McGraw-Hill Education. All rights reserved. No reproduction or distribution without the prior written consent of McGraw-Hill Education.

38. Which economist won the Nobel Prize for using experiments to test the model of supply and demand?

A. Vernon Smith
B. Adam Smith
C. Alfred Marshall
D. Steven Levitt

AACSB: Reflective Thinking
Blooms: Remember
Difficulty: 1 Easy
Topic: Market Equilibrium

39. Which of the following would result from an increase in the demand for a good?

A. Both equilibrium price and quantity would rise.
B. Both equilibrium price and quantity would fall.
C. Equilibrium price would rise, and equilibrium quantity would fall.
D. Equilibrium quantity would rise, and equilibrium price would fall.

AACSB: Reflective Thinking
Blooms: Remember
Difficulty: 1 Easy
Topic: Market Equilibrium

40. Which of the following would result from an increase in the supply of a good?

A. Both equilibrium price and quantity would rise.
B. Both equilibrium price and quantity would fall.
C. Equilibrium price would rise, and equilibrium quantity would fall.
D. Equilibrium quantity would rise, and equilibrium price would fall.

AACSB: Reflective Thinking
Blooms: Remember
Difficulty: 1 Easy
Topic: Market Equilibrium

Copyright © 2014 McGraw-Hill Education. All rights reserved. No reproduction or distribution without the prior written consent of McGraw-Hill Education.

41. Suppose there is a decrease in both the demand for and supply of a good. What happens to equilibrium price and quantity?

A. Equilibrium quantity increases, but the effect on equilibrium price is ambiguous.
B. Equilibrium quantity decreases, but the effect on equilibrium price is ambiguous.
C. Equilibrium price increases, but the effect on equilibrium quantity is ambiguous.
D. Equilibrium price decreases, but the effect on equilibrium quantity is ambiguous.

AACSB: Analytic
Blooms: Understand
Difficulty: 2 Medium
Topic: Market Equilibrium

42. According to basic supply and demand analysis, when hurricane Katrina caused oil prices to rise, what happened to the equilibrium price and quantity of sport utility vehicles?

A. Equilibrium price and quantity both increased.
B. Equilibrium price and quantity both decreased.
C. Equilibrium price increased, and equilibrium quantity decreased.
D. Equilibrium price decreased, and equilibrium quantity increased.

AACSB: Analytic
Blooms: Understand
Difficulty: 2 Medium
Topic: Market Equilibrium

43. If the demand for a good increases at the same time the supply of the good decreases, what happens to equilibrium price and quantity?

A. Equilibrium quantity increases, but the effect on equilibrium price is ambiguous.
B. Equilibrium quantity decreases, but the effect on equilibrium price is ambiguous.
C. Equilibrium price increases, but the effect on equilibrium quantity is ambiguous.
D. Equilibrium price decreases, but the effect on equilibrium quantity is ambiguous.

AACSB: Analytic
Blooms: Understand
Difficulty: 2 Medium

Copyright © 2014 McGraw-Hill Education. All rights reserved. No reproduction or distribution without the prior written consent of McGraw-Hill Education.

Topic: Market Equilibrium

44. What can cause the price of a good to rise?

A. An increase in demand or a decrease in supply
B. An increase in demand or an increase in supply
C. A decrease in demand or an increase in supply
D. A decrease in demand or a decrease in supply

AACSB: Analytic
Blooms: Understand
Difficulty: 2 Medium
Topic: Market Equilibrium

45. What can cause the equilibrium quantity of a good to fall?

A. An increase in demand or an increase in supply
B. A decrease in demand or a decrease in supply
C. An increase in demand or a decrease in supply
D. A decrease in demand or an increase in supply

AACSB: Analytic
Blooms: Understand
Difficulty: 2 Medium
Topic: Market Equilibrium

46. Without more information, the supply and demand model cannot predict the effect on price of:

A. a simultaneous decrease in quantity demanded and increase in quantity supplied.
B. a simultaneous decrease in demand and increase in supply.
C. a simultaneous increase in demand and increase in supply.
D. a simultaneous increase in demand and decrease in supply.

AACSB: Analytic
Blooms: Understand
Difficulty: 2 Medium
Topic: Market Equilibrium

Copyright © 2014 McGraw-Hill Education. All rights reserved. No reproduction or distribution without the prior written consent of McGraw-Hill Education.

47. The _____ the demand curve, the ____ responsive is the amount demanded to price.

A. steeper; less
B. steeper; more
C. flatter; less
D. higher; less

AACSB: Reflective Thinking
Blooms: Remember
Difficulty: 1 Easy
Topic: Elasticities of Demand and Supply

48. Suppose there is an increase in the supply of a good. Which of the following statements is true?

A. The closer the demand curve is to being vertical, the larger the decrease in equilibrium price, and the smaller the increase in equilibrium quantity.
B. The closer the demand curve is to being horizontal, the larger the decrease in equilibrium price, and the smaller the increase in equilibrium quantity.
C. The closer the demand curve is to being vertical, the smaller the decrease in equilibrium price, and the larger the increase in equilibrium quantity.
D. The closer the demand curve is to being vertical, the larger the increase in equilibrium price, and the smaller the decrease in equilibrium quantity.

AACSB: Reflective Thinking
Blooms: Remember
Difficulty: 1 Easy
Topic: Elasticities of Demand and Supply

Copyright © 2014 McGraw-Hill Education. All rights reserved. No reproduction or distribution without the prior written consent of McGraw-Hill Education.

49. Supply curves tend to be ____ in the _____.

A. steeper; long run
B. flatter; long run
C. flatter; short run
D. negatively-sloped; short run and in the long run

AACSB: Reflective Thinking
Blooms: Remember
Difficulty: 1 Easy
Topic: Elasticities of Demand and Supply

50. Which of the following is the formula for the elasticity of Y with respect to X?

A. E = (percent change in Y)/(percent change in X)
B. E = (percent change in X)/(percent change in Y)
C. E = (change in Y)/(change in X)
D. E = (change in X)/(change in Y)

AACSB: Reflective Thinking
Blooms: Remember
Difficulty: 1 Easy
Topic: Elasticities of Demand and Supply

51. Which of the following statements about elasticity measures is true?

A. Elasticities are always positive values.
B. Values that are close to zero indicate greater responsiveness.
C. Values that are further from zero indicate greater responsiveness.
D. Values that are further from zero indicate less elasticity.

AACSB: Reflective Thinking
Blooms: Remember
Difficulty: 1 Easy
Topic: Elasticities of Demand and Supply

Copyright © 2014 McGraw-Hill Education. All rights reserved. No reproduction or distribution without the prior written consent of McGraw-Hill Education.

52. According to Table 2.1, which presents hypothetical data on price elasticity of demand, which good's demand is most sensitive to changes in price?

Good	Price Elasticity of Demand
Car Repair	-1.2
Bread	-.2
Electricity	-.1
Lamb	-2.7

Table 2.1

A. Car Repair
B. Bread
C. Electricity
D. Lamb

AACSB: Analytic
Blooms: Apply
Difficulty: 3 Hard
Topic: Elasticities of Demand and Supply

53. According to Table 2.1, which presents hypothetical data on price elasticity of demand, which of the following is true about lamb?

Good	Price Elasticity of Demand
Car Repair	-1.2
Bread	-.2
Electricity	-.1
Lamb	-2.7

Table 2.1

A. Each 2.7% change in the price of lamb causes a 1% change in the quantity demanded of lamb.
B. The demand for lamb is inelastic.
C. Each 1% change in the price of lamb causes a 2.7% change in the quantity demanded of lamb.
D. Lamb is a normal good.

AACSB: Analytic

Copyright © 2014 McGraw-Hill Education. All rights reserved. No reproduction or distribution without the prior written consent of McGraw-Hill Education.

Blooms: Apply
Difficulty: 3 Hard
Topic: Elasticities of Demand and Supply

54. According to Table 2.1, which presents hypothetical data on price elasticity of demand, which of the following would be true if the price of all four goods were to increase by 3%?

Good	Price Elasticity of Demand
Car Repair	-1.2
Bread	-.2
Electricity	-.1
Lamb	-2.7

Table 2.1

A. The quantity of car repairs demanded would decrease by a smaller percentage than would the quantity of bread demanded.
B. The quantity of car repairs demanded would increase by a smaller percentage than would the quantity of lamb demanded.
C. The quantity of electricity demanded would decrease by a smaller percentage than would the quantity of lamb demanded.
D. The quantity of electricity demanded would increase by a smaller percentage than would the quantity of bread demanded.

AACSB: Analytic
Blooms: Apply
Difficulty: 3 Hard
Topic: Elasticities of Demand and Supply

55. Suppose a good has a demand curve given by Q = 20 - 8 × P. What is the price elasticity of demand if the price is $2?

A. -4
B. -1/16
C. 1/2
D. -1/2

AACSB: Analytic
Blooms: Apply

Copyright © 2014 McGraw-Hill Education. All rights reserved. No reproduction or distribution without the prior written consent of McGraw-Hill Education.

Difficulty: 3 Hard
Topic: Elasticities of Demand and Supply

56. For a linear demand curve, demand is ____ elastic at _____ prices.

A. more; higher
B. less; higher
C. more; lower
D. constantly; all

AACSB: Reflective Thinking
Blooms: Remember
Difficulty: 1 Easy
Topic: Elasticities of Demand and Supply

57. Demand is said to be *elastic* when:

A. the percentage change in the amount demanded is smaller than the percentage change in price.
B. the demand curve is relatively flat.
C. the elasticity of demand is less than -1.
D. the elasticity of demand is greater than -1.

AACSB: Reflective Thinking
Blooms: Remember
Difficulty: 1 Easy
Topic: Elasticities of Demand and Supply

58. Demand is said to be *perfectly inelastic* when:

A. the demand curve is horizontal.
B. the elasticity of demand is infinite.
C. the elasticity of demand is zero.
D. consumers are highly responsive to change in the price of a good.

AACSB: Reflective Thinking
Blooms: Remember

Copyright © 2014 McGraw-Hill Education. All rights reserved. No reproduction or distribution without the prior written consent of McGraw-Hill Education.

Difficulty: 1 Easy
Topic: Elasticities of Demand and Supply

59.

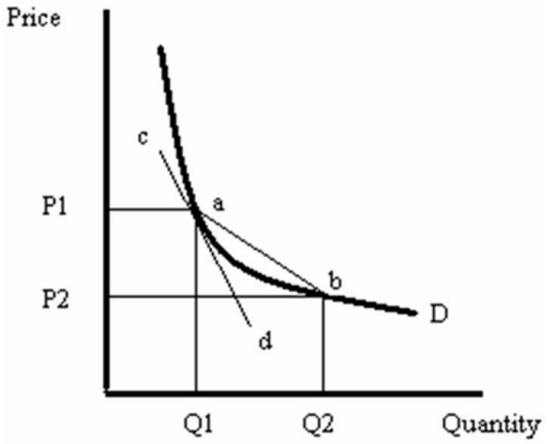

Figure 2.4

Refer to Figure 2.4. The elasticity of demand at point *a* is given by:

A. the slope of line *cd* times (P1/Q1).
B. the slope of line *ab* times (Q1/P1).
C. the inverse of the slope of line *cd* times (P1/Q1).
D. the inverse of the slope of line *ab* times (Q1/P1).

AACSB: Analytic
Blooms: Understand
Difficulty: 2 Medium
Topic: Elasticities of Demand and Supply

60. Isoelastic demand means that:

A. the elasticity of demand is equal to -1.
B. demand is completely unresponsive to price.
C. the elasticity is demand is infinite.
D. the demand function has the same elasticity at every price.

AACSB: Analytic
Blooms: Understand
Difficulty: 2 Medium

Copyright © 2014 McGraw-Hill Education. All rights reserved. No reproduction or distribution without the prior written consent of McGraw-Hill Education.

Topic: Elasticities of Demand and Supply

61. If a firm knows that the demand for its product is inelastic, it could generate more revenue by:

A. lowering the price, because the resulting change in sales would be relatively large.
B. raising the price, because the resulting change in sales would be relatively large.
C. lowering the price, because the resulting change in sales would be relatively small.
D. raising the price, because the resulting change in sales would be relatively small.

AACSB: Analytic
Blooms: Apply
Difficulty: 3 Hard
Topic: Elasticities of Demand and Supply

62. Total expenditures on a company's product will be largest when it is priced such that the elasticity of demand:

A. equals -1.
B. is greater than -1.
C. is less than -1.
D. equals 0.

AACSB: Analytic
Blooms: Understand
Difficulty: 2 Medium
Topic: Elasticities of Demand and Supply

63. In general, supply curves with an elasticity of supply between 0 and 1 are referred to as:

A. inelastic.
B. elastic.
C. perfectly elastic.
D. perfectly inelastic.

AACSB: Reflective Thinking
Blooms: Remember
Difficulty: 1 Easy

Copyright © 2014 McGraw-Hill Education. All rights reserved. No reproduction or distribution without the prior written consent of McGraw-Hill Education.

Topic: Elasticities of Demand and Supply

64. When the demand curve shifts, the ___ elastic the supply curve at the initial equilibrium price, the _____ the change in equilibrium price and the _____ the change in equilibrium quantity.

A. more; larger; smaller
B. less; larger; smaller
C. more; larger; larger
D. less; smaller; larger

AACSB: Analytic
Blooms: Understand
Difficulty: 2 Medium
Topic: Elasticities of Demand and Supply

65. An inferior good is characterized by:

A. a positive income elasticity of demand.
B. a negative income elasticity of demand.
C. a negative price elasticity of demand.
D. a positive price elasticity of demand.

AACSB: Reflective Thinking
Blooms: Remember
Difficulty: 1 Easy
Topic: Elasticities of Demand and Supply

66. Complements are characterized by:

A. negative cross-price elasticity of demand.
B. positive cross-price elasticity of demand.
C. cross-price elasticity of demand equal to zero.
D. cross price elasticity of demand equal to -1.

AACSB: Reflective Thinking
Blooms: Remember
Difficulty: 1 Easy

Copyright © 2014 McGraw-Hill Education. All rights reserved. No reproduction or distribution without the prior written consent of McGraw-Hill Education.

67. Refer to Table 2.2, which presents hypothetical data on cross-price elasticity of demand estimates. Which goods are the *best* substitutes?

Demand Change	Price Change	Cross-Price Elasticity
Coke	Pepsi	0.70
Hard Liquor	Beer	-0.11
Beef	Chicken	0.02
Cheese	Butter	-0.61

Table 2.2

A. Coke and Pepsi
B. Hard Liquor and Beer
C. Beef and Chicken
D. Cheese and Butter

AACSB: Analytic
Blooms: Apply
Difficulty: 3 Hard
Topic: Elasticities of Demand and Supply

68. Suppose that when the price of hot dogs is $2 per package, there is a demand for 10,000 bags of hot dog buns. When the price of hot dogs is $3 per package, the demand for hot dog buns falls to 8,000 bags. What is the cross-price elasticity of demand for hot dogs and hot dog buns?

A. -0.4
B. -0.25
C. 4
D. 0.25

AACSB: Analytic
Blooms: Apply
Difficulty: 3 Hard
Topic: Elasticities of Demand and Supply

Copyright © 2014 McGraw-Hill Education. All rights reserved. No reproduction or distribution without the prior written consent of McGraw-Hill Education.

69. According to the text, which of the following statements is true?

A. The price elasticity of Honda Accords exceeds the price elasticity of demand for BMWs.
B. The price elasticity of BMWs exceeds the price elasticity of demand for Honda Accords.
C. The cross-price elasticity of demand for Hondas and BMWs is relatively large.
D. The income elasticity of demand for BMWs is negative.

AACSB: Analytic
Blooms: Remember
Difficulty: 1 Easy
Topic: Elasticities of Demand and Supply

70. Along a straight-line demand curve:

A. both the slope and the price elasticity are constant.
B. the slope is constant but the price elasticity is not.
C. the slope is not constant, but the price elasticity is.
D. neither the slope nor the price elasticity is constant.

AACSB: Analytic
Blooms: Understand
Difficulty: 2 Medium
Topic: Elasticities of Demand and Supply

Essay Questions

Copyright © 2014 McGraw-Hill Education. All rights reserved. No reproduction or distribution without the prior written consent of McGraw-Hill Education.

71. What is the difference between a change in demand and a change in the quantity demanded of a good? Illustrate you answer using carefully labeled graphs.

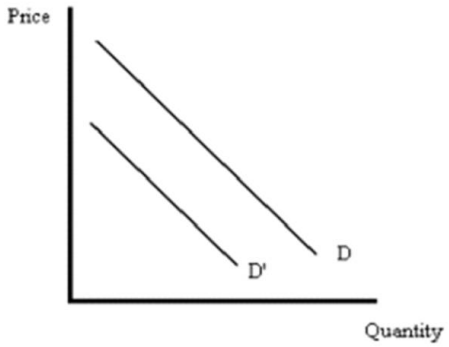

A change (decrease) in demand.

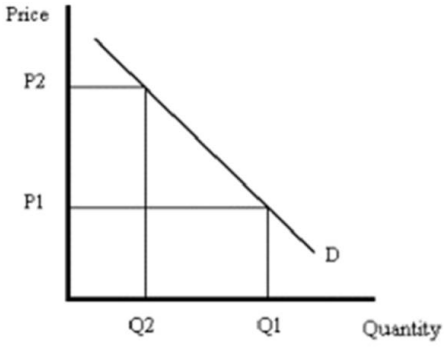

A change (decrease) in quantity demanded.

A change in demand is caused by a change in any factor other than price that affects demand. A change in demand is shown by a shift in a demand curve. A change in quantity demanded results from a change in price and is represented by a movement along the demand curve.

AACSB: Analytic
Blooms: Apply
Difficulty: 3 Hard
Topic: Demand

Copyright © 2014 McGraw-Hill Education. All rights reserved. No reproduction or distribution without the prior written consent of McGraw-Hill Education.

72. Using a graph, explain how an increase in technology will affect the equilibrium price and quantity of DVD players. Again using a graph, explain what happens in the market for video cassette recorders.

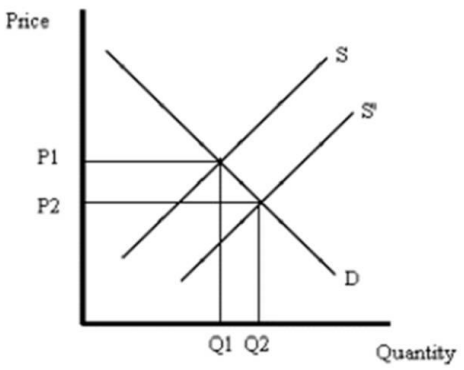

DVD Players

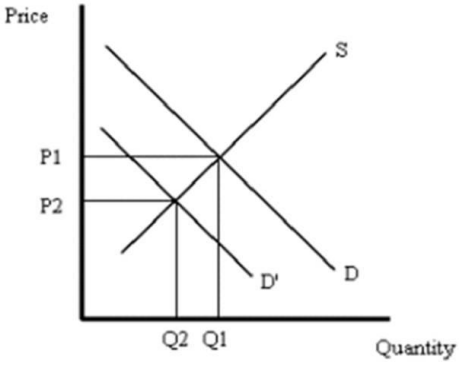

Video Cassette Players

The increase in technology causes the supply curve for DVD players to shift to the right. The result is a lower equilibrium price and a higher equilibrium quantity. Because DVD players and Video Cassette players are substitutes, the demand for video cassette players will decrease. As a result, both the equilibrium price and quantity will decrease.

AACSB: Analytic
Blooms: Apply
Difficulty: 3 Hard
Topic: Market Equilibrium

Copyright © 2014 McGraw-Hill Education. All rights reserved. No reproduction or distribution without the prior written consent of McGraw-Hill Education.

73. Suppose bad weather destroys a significant portion of the nations' corn crop. Will total expenditures on corn increase or decrease? Illustrate your answer with a graph.

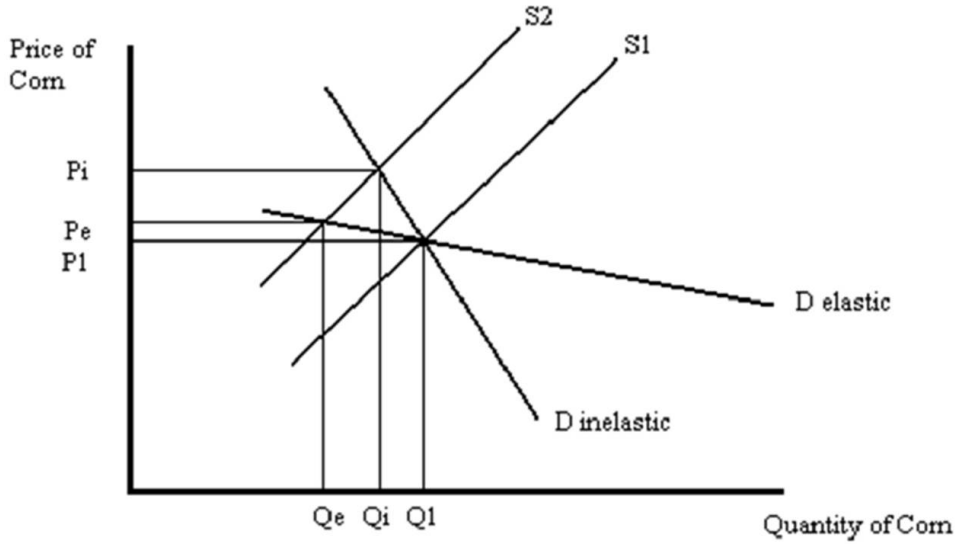

When bad weather destroys a significant amount of the nation's corn crop, the supply curve for corn will shift to the left. The resulting magnitudes of the changes in the equilibrium price and quantity of corn will depend upon whether demand for corn is elastic or inelastic.

If the demand for corn is elastic, then the resulting change in price (P1 to Pe) is proportionately smaller than the change in quantity (Q1 to Qe). As a result, total expenditures on corn will decrease. If the demand for corn is inelastic, then the resulting change in price (P1 to Pi) is proportionately greater than the change in quantity (Q1 to Qi). As a result, total expenditures on corn will increase.

AACSB: Analytic
Blooms: Apply
Difficulty: 3 Hard
Topic: Market Equilibrium

Copyright © 2014 McGraw-Hill Education. All rights reserved. No reproduction or distribution without the prior written consent of McGraw-Hill Education.

74. Recall that a linear demand curve has the form Q = A - BP, where P is price and A and B are positive numbers. Suppose that when price is $5 the amount demanded is 100 and the elasticity of demand is -2. What are the values of A and B?

E = -B × (P/Q), so -2 = -B × (5/100) which implies that B = 40. Now, using Q = A - BP, we have 100 = A - 40(5), which implies that A = 300.

AACSB: Analytic
Blooms: Apply
Difficulty: 3 Hard
Topic: Elasticities of Demand and Supply

75. Why are total expenditures on a good maximized at the point on the demand curve where the price elasticity of demand equals -1? Explain your answer using the appropriate algebra.

When total expenditures are maximized, neither an increase of decrease in price will increase expenditures. This is only true when E = -1. The formula for price elasticity of demand is E = (%Δ Q)/(%Δ P). If E > -1 (that is, if demand is elastic) then (%Δ Q) > (%Δ P). This is implies that a relatively small decrease in price will increase sales by a relatively larger amount, so total expenditures on the good will increase. If E < -1 (that is, if demand is inelastic) then (%Δ Q) < (%Δ P). This is implies that a relatively large increase in price will decrease sales by a relatively smaller amount, so total expenditures on the good will increase. Thus, when E > -1, total expenditures can be increased by lowering the price of the good.

AACSB: Analytic
Blooms: Apply
Difficulty: 3 Hard
Topic: Demand

Copyright © 2014 McGraw-Hill Education. All rights reserved. No reproduction or distribution without the prior written consent of McGraw-Hill Education.

76. Suppose that an increase in oil prices causes the supply curve of gasoline to shift. Using a graph, illustrate the resulting changes in equilibrium price and quantity in both the short run and the long run.

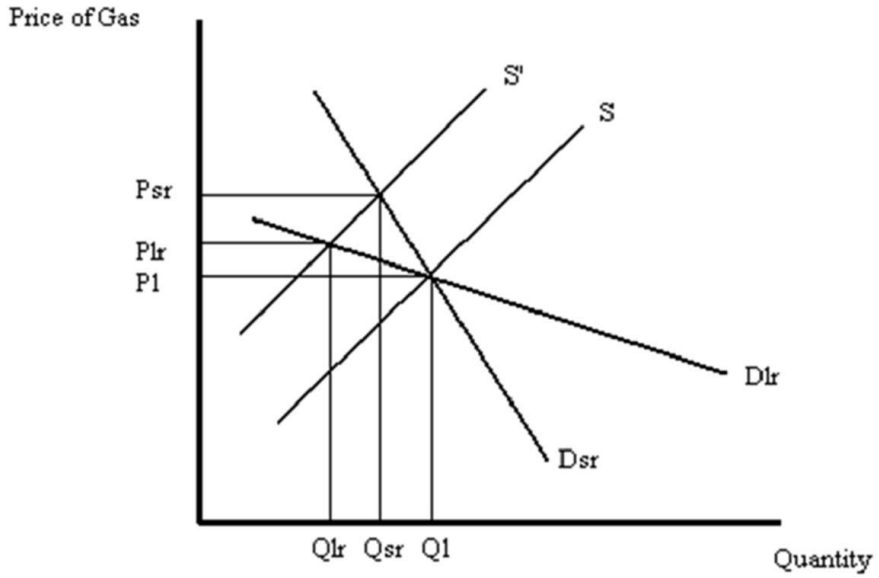

The impact of a decrease in the supply of gasoline on the equilibrium price and quantity of gasoline depends upon the price elasticity of demand for gasoline. The demand for gasoline is much more inelastic in the short run than in the long run. Consumers have time to find substitutes (such as carpooling, more fuel efficient cars) in the long run. The situation is analyzed in the figure below. The market is originally in equilibrium at P1 and Q1. The decrease in the supply of gasoline is shown by the leftward shift of the supply curve from S to S'. In the short run, the relatively inelastic demand for gasoline is shown by the relatively steep slope of demand curve D_{sr}. In the short run then, equilibrium price becomes P_{sr} and equilibrium quantity is Q_{sr}. In the long run, as consumers adjust to the higher price of gasoline, demand becomes more elastic. This is shown by the relatively flat slope of demand curve D_{lr}. In the long run, the equilibrium price is P_{lr} (which is less than P_{sr}) and the equilibrium quantity is Q_{lr} (which is less than Q_{sr}).

AACSB: Analytic
Blooms: Apply
Difficulty: 3 Hard
Topic: Supply

Copyright © 2014 McGraw-Hill Education. All rights reserved. No reproduction or distribution without the prior written consent of McGraw-Hill Education.

77. Suppose the demand function for the Toyota Camry is given by $Q_d = 500 - 12P_C + 10P_H - 5P_G + 0.0001M$, where P_C is the price of the Toyota Camry (in thousands), P_H is the price of the Honda Accord (in thousands), P_G is the price of gas (per gallon) and M is income. Further, suppose the supply curve for the Toyota Camry is given by $Qs = 20P_C - 55$.

a. What is the demand curve for the Toyota Camry if the price of the Accord is $25,000, gas is $2 per gallon and income is $50,000?
b. What is the equilibrium price and quantity in the market for Toyota Camrys?
c. Is demand elastic or inelastic at the equilibrium price?
d. What is the cross price elasticity of demand between Camrys and Accords at equilibrium?
e. What is the income elasticity of demand for Camrys at equilibrium?

a. $Q_d = 745 - 12P_C$.
b. P = $25,000, Q = 445.
c. -12 × (25/445) = -0.67, which implies that demand is inelastic.
d. 10 × (25/445) = 0.56.
e. 0.0001 × (50,000/445) = 0.11.

AACSB: Analytic
Blooms: Apply
Difficulty: 3 Hard
Topic: Elasticities of Demand and Supply

Copyright © 2014 McGraw-Hill Education. All rights reserved. No reproduction or distribution without the prior written consent of McGraw-Hill Education.

Full all chapters instant download please go to Solutions Manual, Test Bank site: downloadlink.org